Reading

Graph

Graph

Questions 1 – 2 Look at the table.

Name	Height	Weight	Language
Megen	170 cm	70 kg	Chinese, Japanese, English
Thomas	175 cm	65 kg	Thai, English
Daniel	180 cm	65 kg	English, Chinese

Name	Height	Weight	Language
Megen	170 cm	70 kg	Chinese, Japanese, English
Thomas	175 cm	65 kg	Thai, English
Daniel	180 cm	65 kg	English, Chinese

2. Which language can everyone speak?

1. Thai
2. English
3. Chinese
4. Japanese

Name	Height	Weight	Language
Megen	170 cm	70 kg	Chinese, Japanese, English
Thomas	175 cm	65 kg	Thai, English
Daniel	180 cm	65 kg	English, Chinese

2. Which of the following is correct?

1. Megan is taller than Daniel, but lighter than Thomas.
2. Thomas is taller than Megan, but lighter than Daniel.
3. Thomas is shorter than Daniel, but heavier than Megan.
4. Megan is shorter than Thomas, but heavier than Daniel.

3. The sea is 71% of the earth's surface while land is 29%. Which graph is correct?

1.

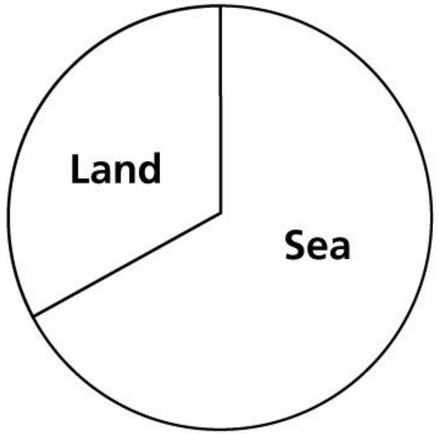

2.

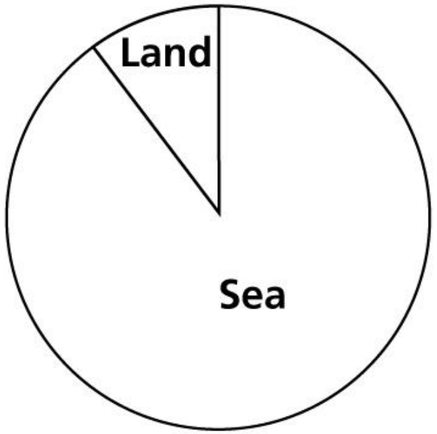

3.

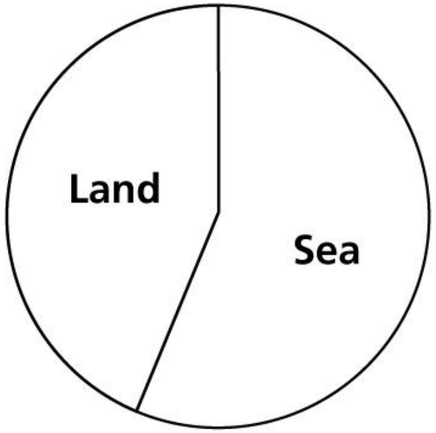

4.

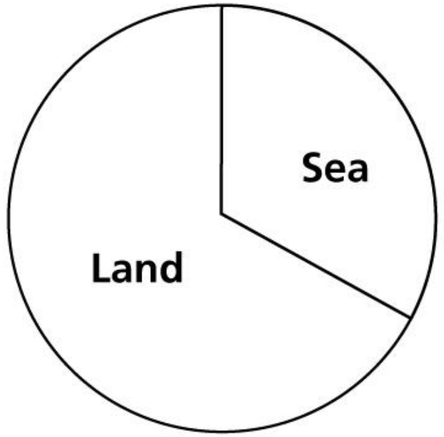

Questions 4 – 6 Look at the bar chart.

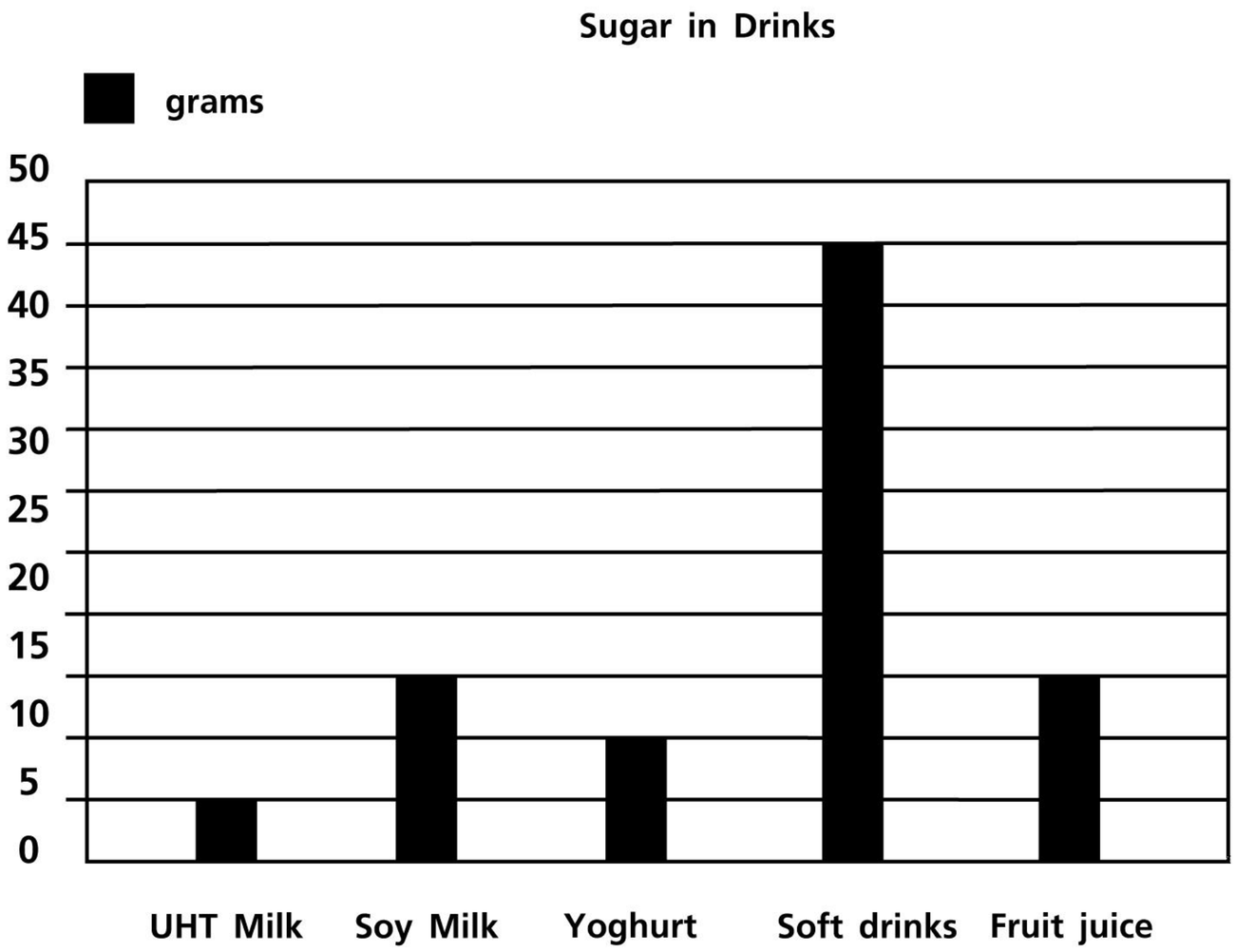

4.

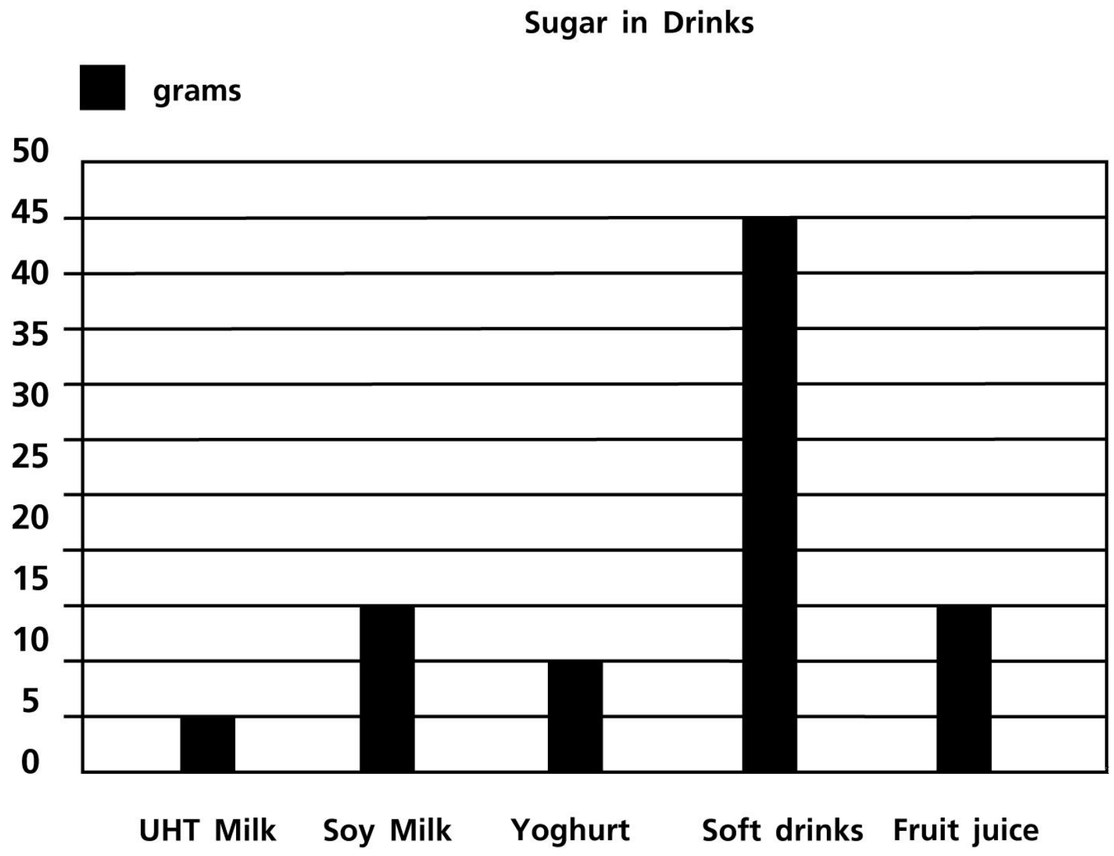

Which drink has ten grams of sugar?

1. UHT milk
2. Soy milk
3. Yoghurt
4. Fruit juice

5.

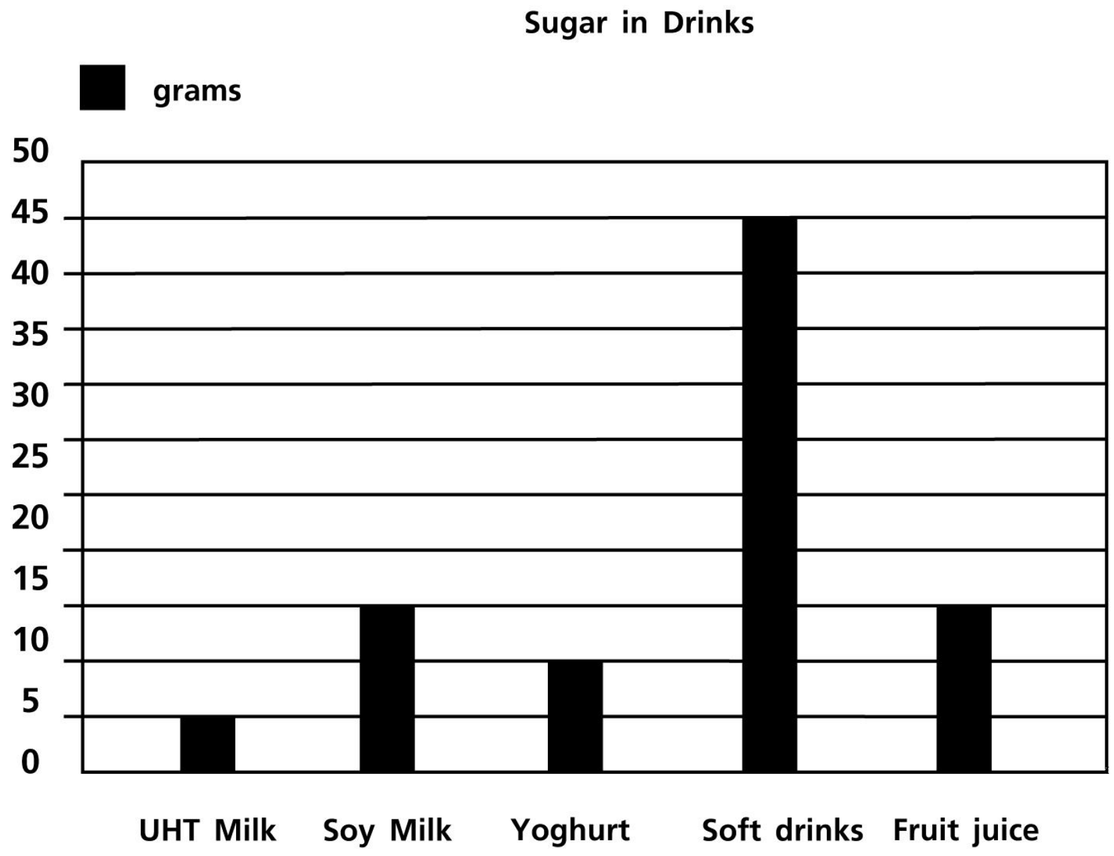

Which drink has the most sugar?

1. UHT milk
2. Soy milk
3. Yoghurt
4. Fruit juice

6.

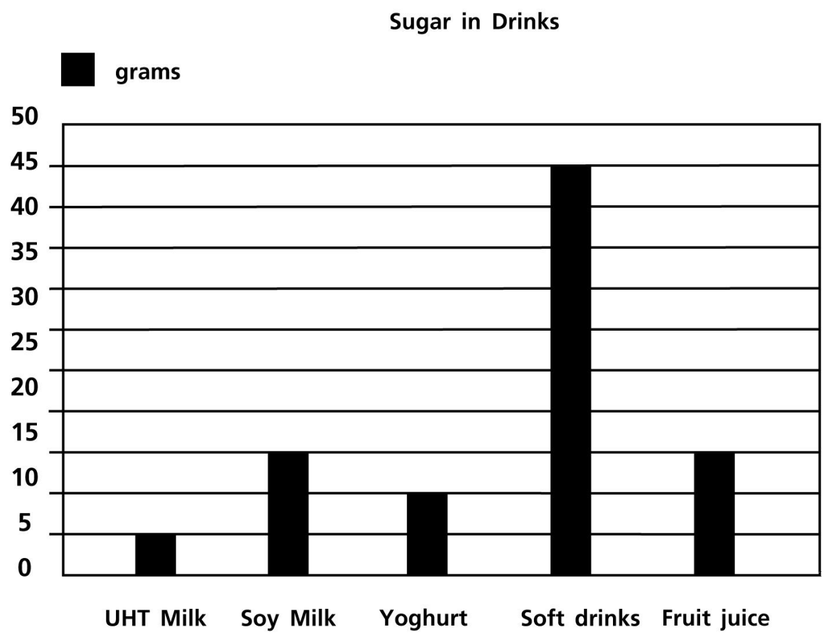

Which sentence is correct?

1. UHT milk has no sugar.
2. Soy milk has the least sugar.
3. Yoghurt has less sugar than soft drinks.
4. Fruit juice has more sugar than soy milk.

Garden Flowers

Flowers in the Garden		Total
Daisies	𝍸 𝍸 𝍸

Questions 8 – 10

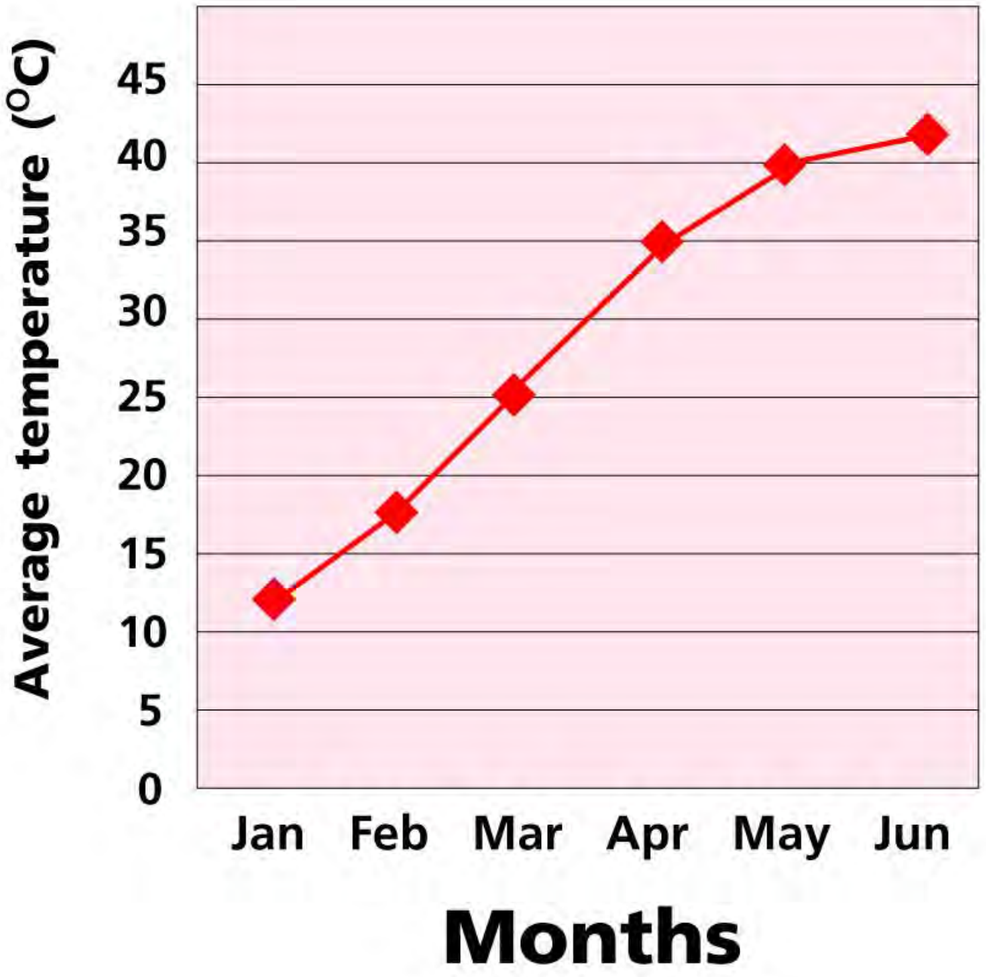

8.

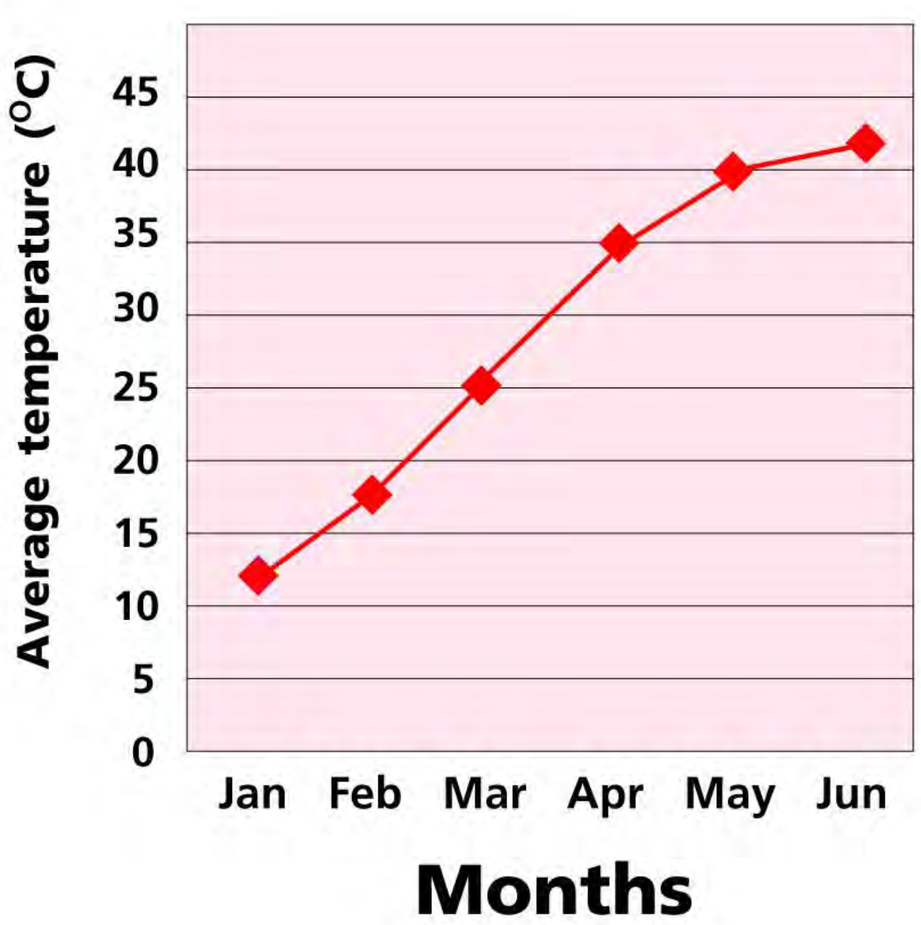

What kind of information is shown above?

1. A table
2. A pie chart
3. A line graph
4. A bar graph

9.

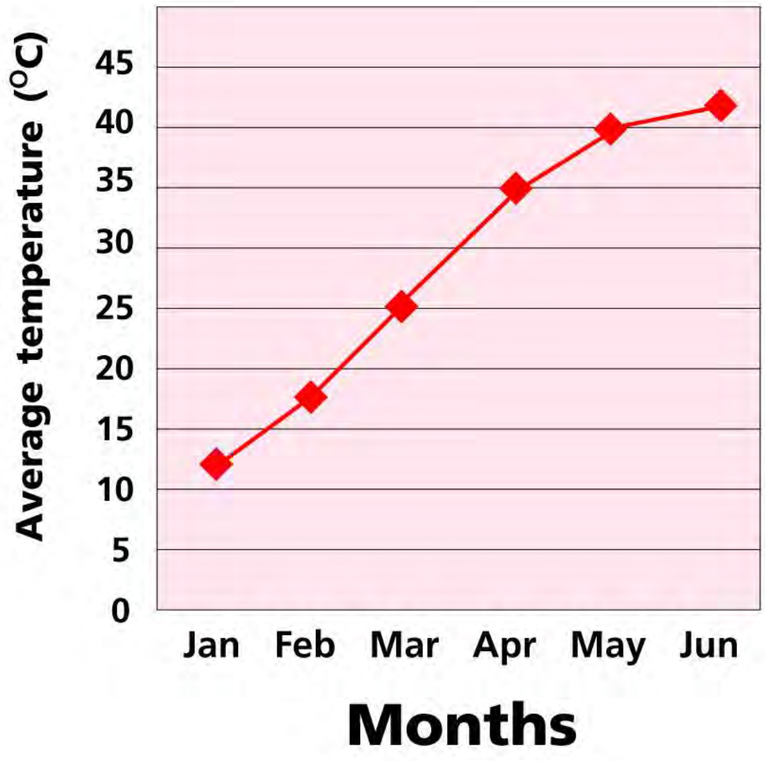

Which sentence is correct?

1. The graph shows the average temperatures throughout the year.
2. The average temperature in March is approximately 18 degrees Celsius.
3. On average May is warmer than February.
4. The average temperature in May is lower than the average temperature in April by 5 degrees Celsius.

10.

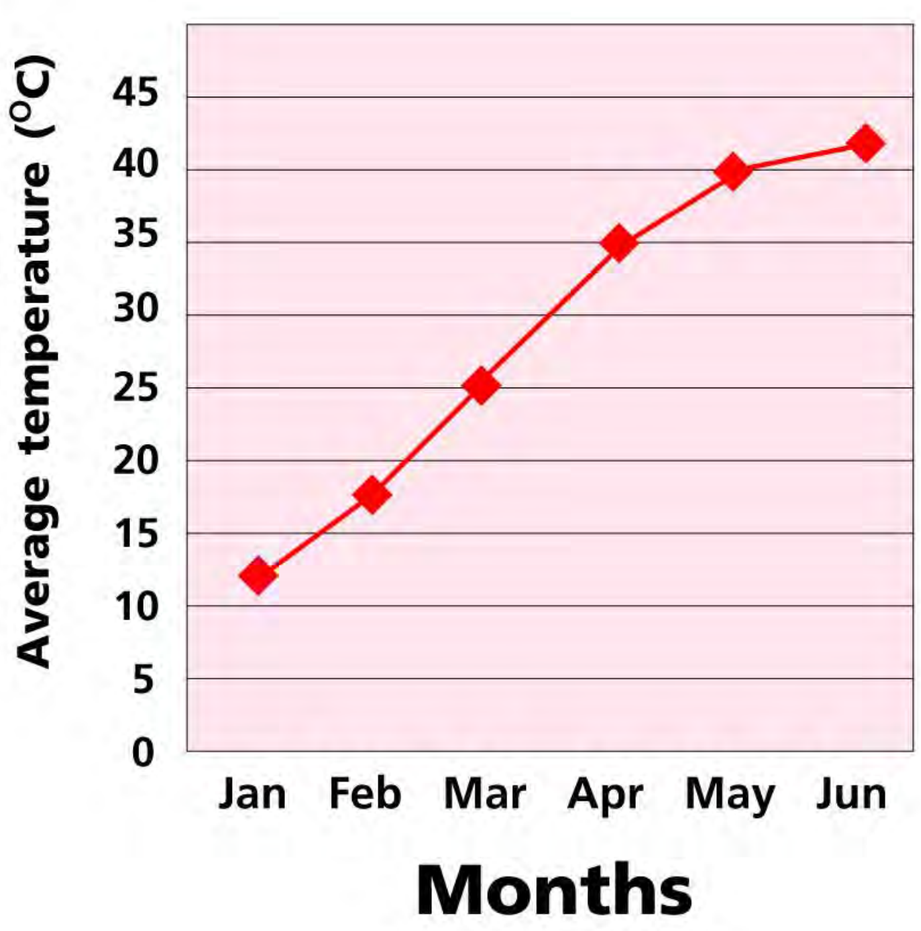

What is the coldest month?

1. January
2. March
3. April
4. June

Questions 11 - 13

Favorite Sports

Football	𝍸 𝍸 𝍸
Rugby	𝍸 𝍸 𝍸 III
Volleyball	𝍸 𝍸 III
Tennis	𝍸 𝍸 𝍸 𝍸

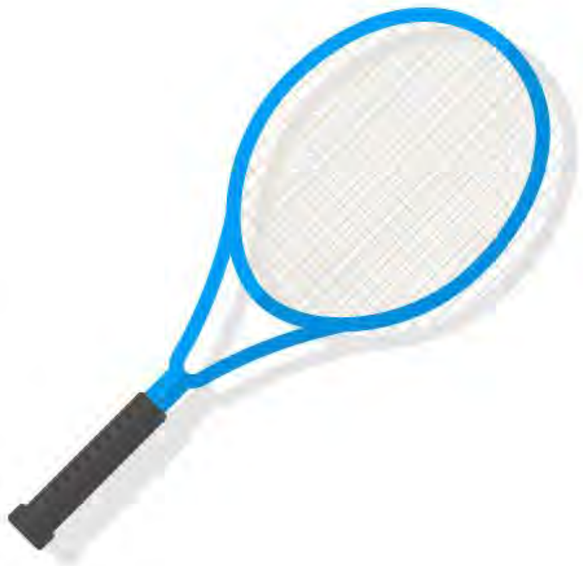

11. How many kids chose volleyball as their favorite sports?

1. 15
2. 18
3. 13
4. 20

Favorite Sports

Football	𝍸 𝍸 𝍸
Rugby	𝍸 𝍸 𝍸 III
Volleyball	𝍸 𝍸 III
Tennis	𝍸 𝍸 𝍸 𝍸

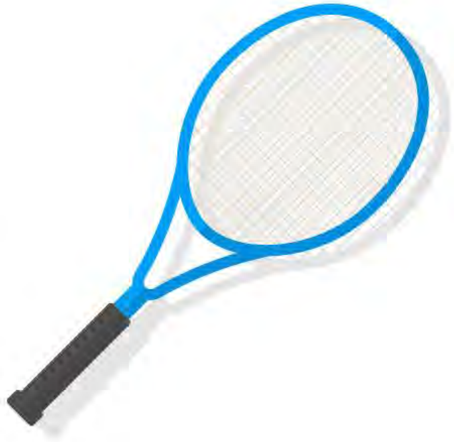

12. How many more kids like tennis than football?

1. 5
2. 4
3. 3
4. 2

Favorite Sports

Football	卌 卌 卌
Rugby	卌 卌 卌 III
Volleyball	卌 卌 III
Tennis	卌 卌 卌 卌

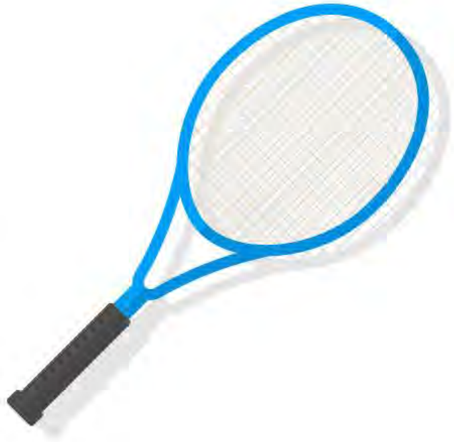

13.

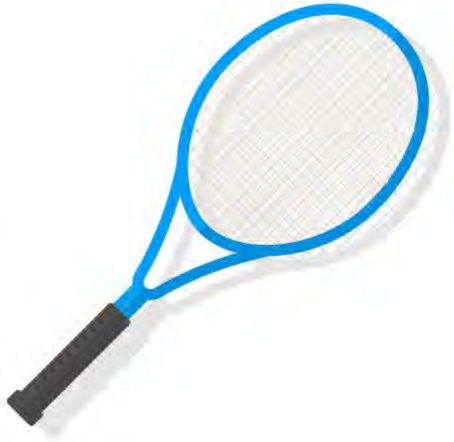

What is the third most popular sport?

1. Football
2. Rugby
3. Volleyball
4. Tennis

Favorite Sports

Football	𝍸 𝍸 𝍸
Rugby	𝍸 𝍸 𝍸 III
Volleyball	𝍸 𝍸 III
Tennis	𝍸 𝍸 𝍸 𝍸

Questions 14 - 16

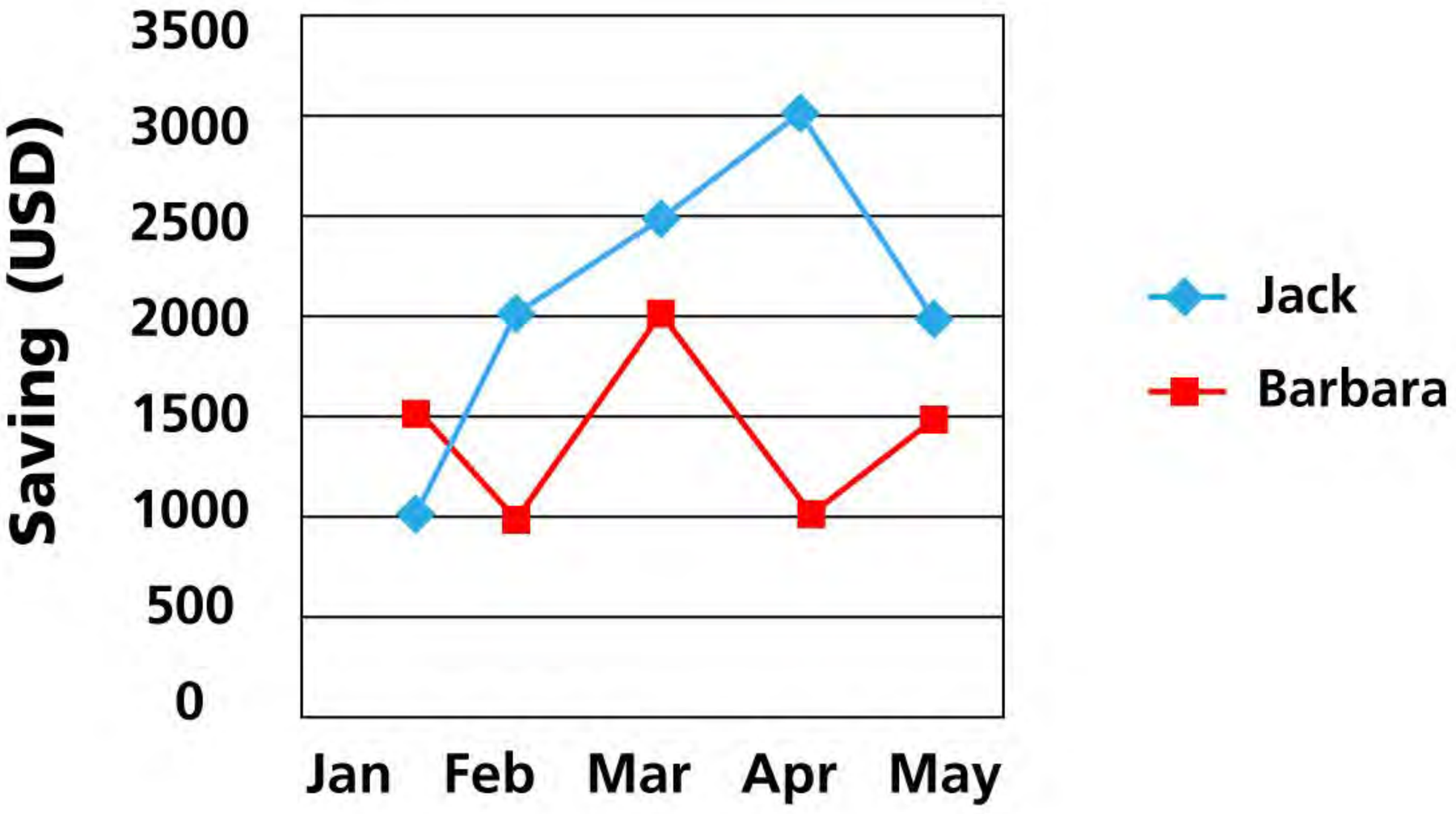

14.

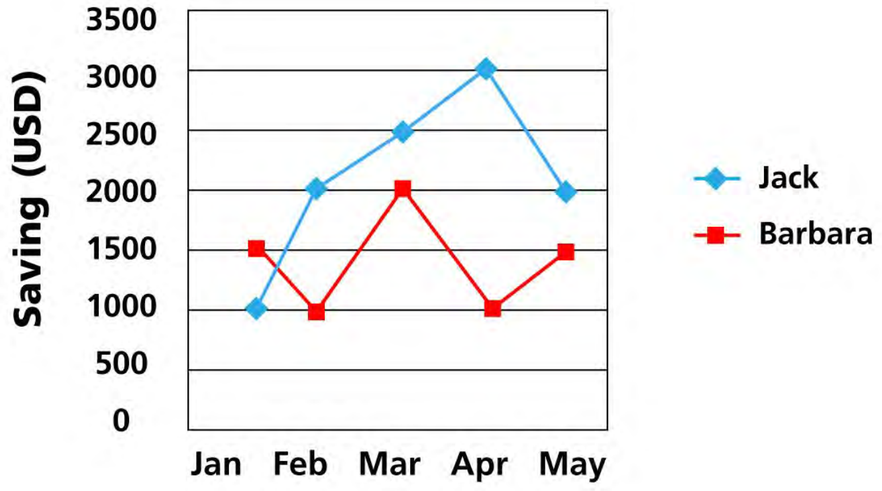

What does the graph show?

1. Jack's and Barbara's salaries
2. Jack's and Barbara's monthly savings
3. Jack's and Barbara's monthly expenses
4. Jack's and Barbara's annual savings

15.

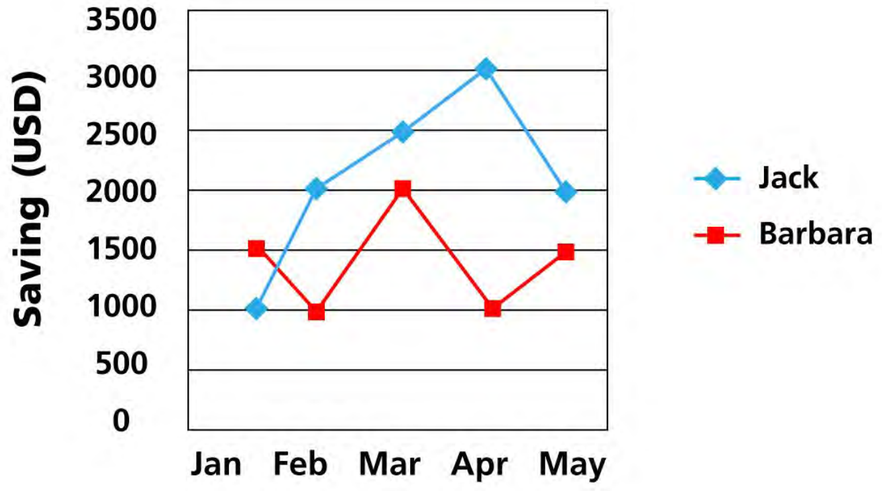

Which sentence is correct?

1. Jack always saves more than Barbara.
2. Jack saves the least in April.
3. Jack's saving is always increasing.
4. The gap between Jack's saving and Barbara's saving is widest in April.

16.

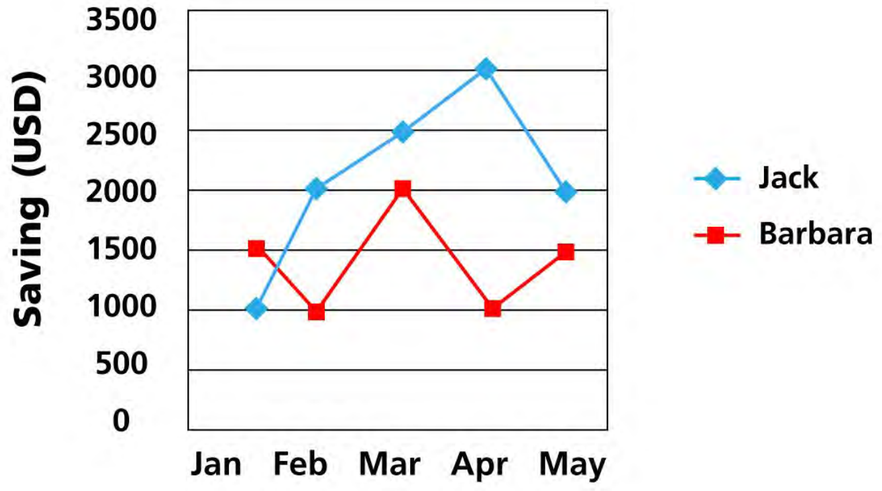

Which of the following numbers are NOT equal?

1. Jack's saving in February and Jack's saving in May
2. Barbara's saving in February and Barbara's saving in April
3. Jack's saving in January and Barbara's saving in May
4. Jack's saving in February and Barbara's saving in March

Questions 17 - 20

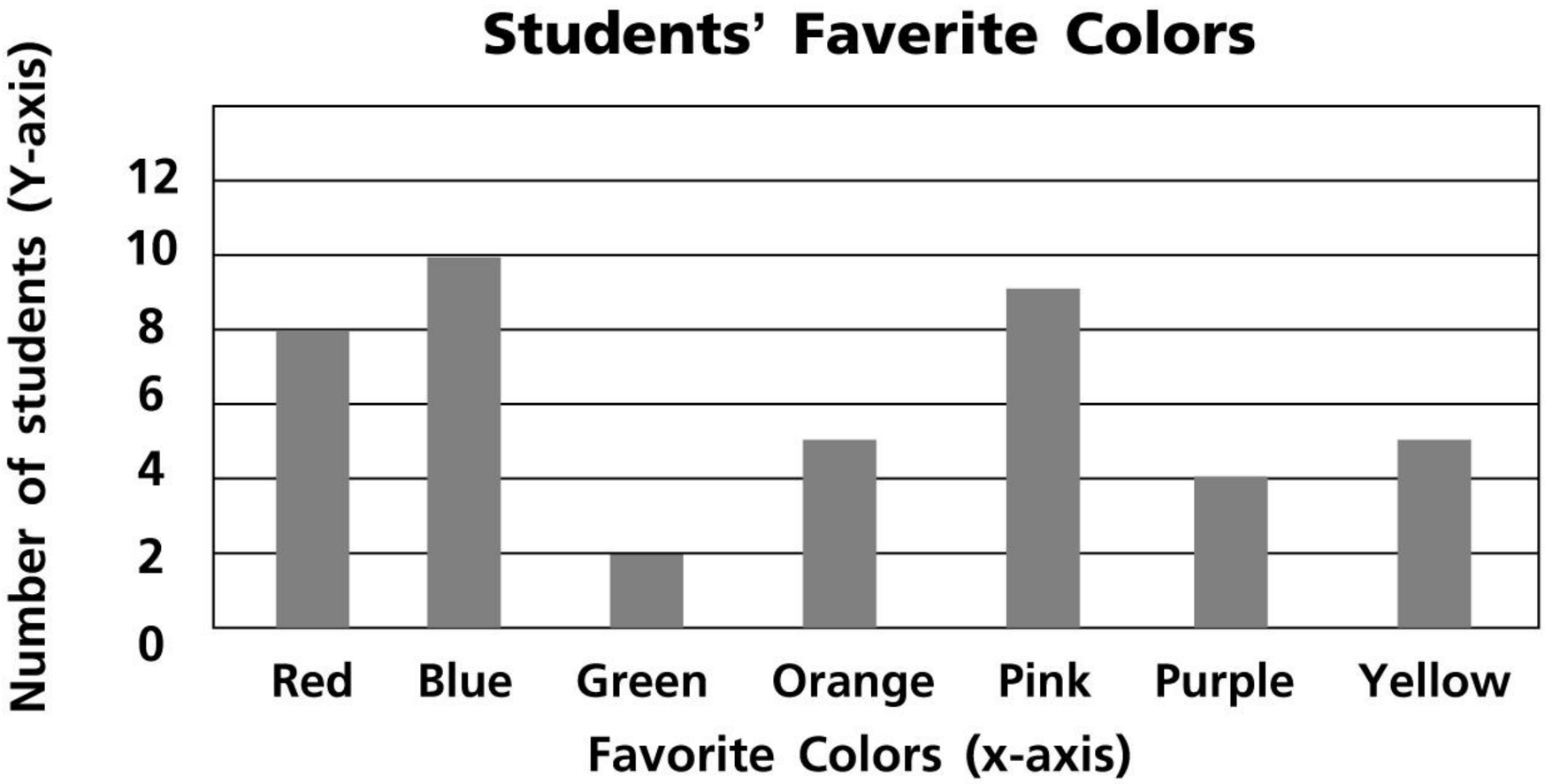

17. How many students chose pink as their favorite color?

1. 7
2. 8
3. 9
4. 10

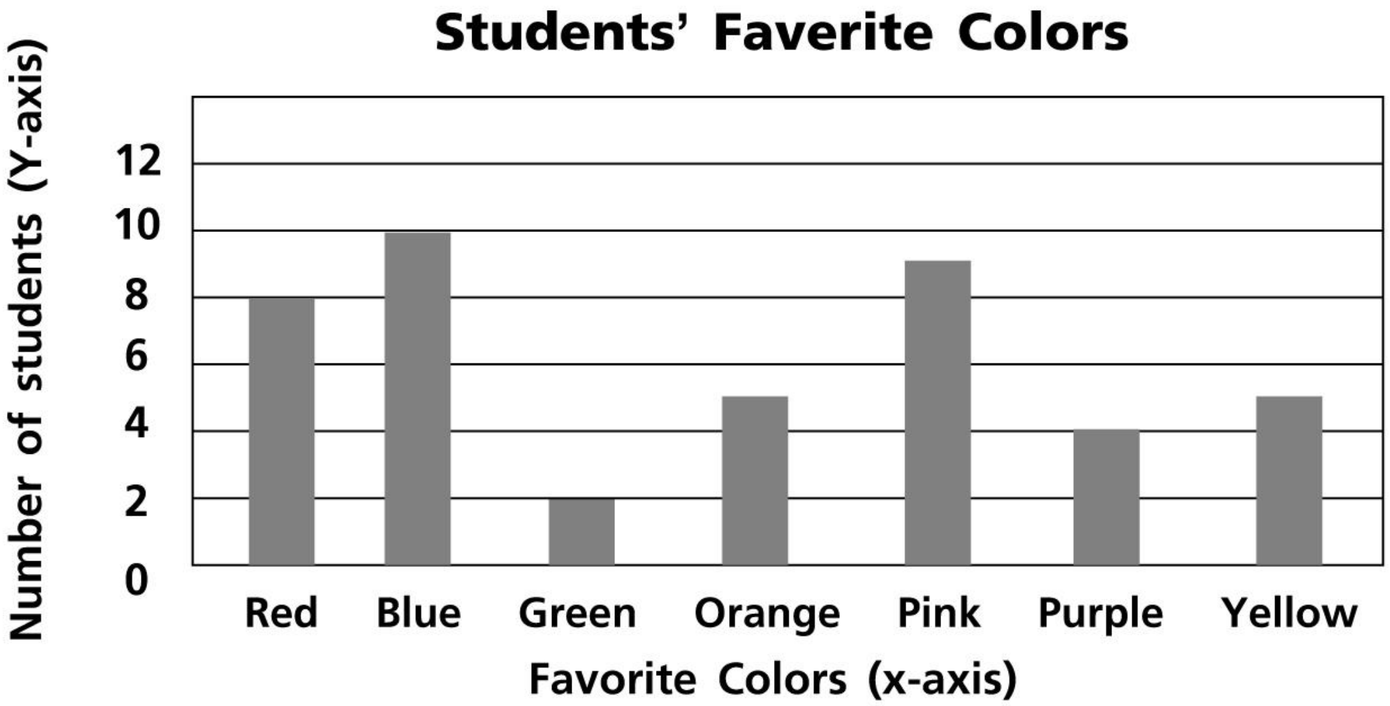

18. How many more studnets chose red than green?

1. 8
2. 6
3. 4
4. 2

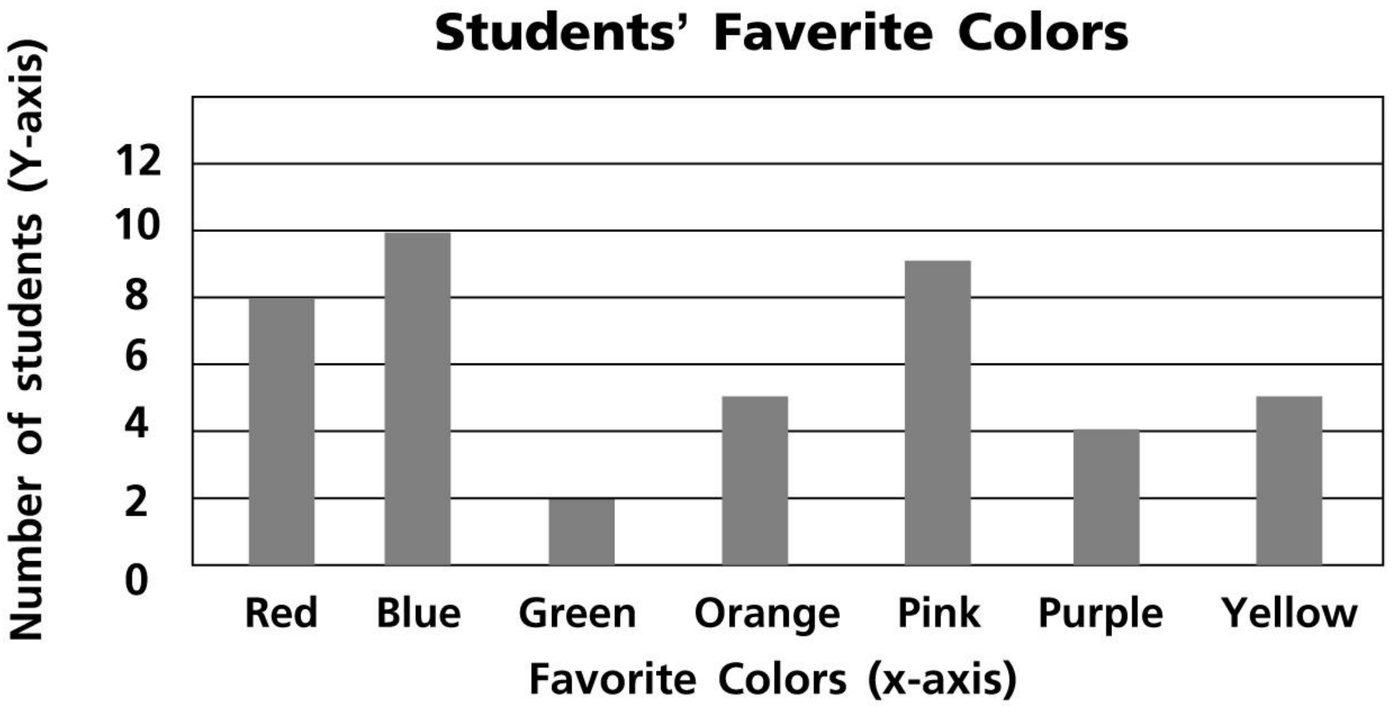

19. If two fewer students voted for green, how many votes would green have?

1. 6
2. 4
3. 2
4. 0

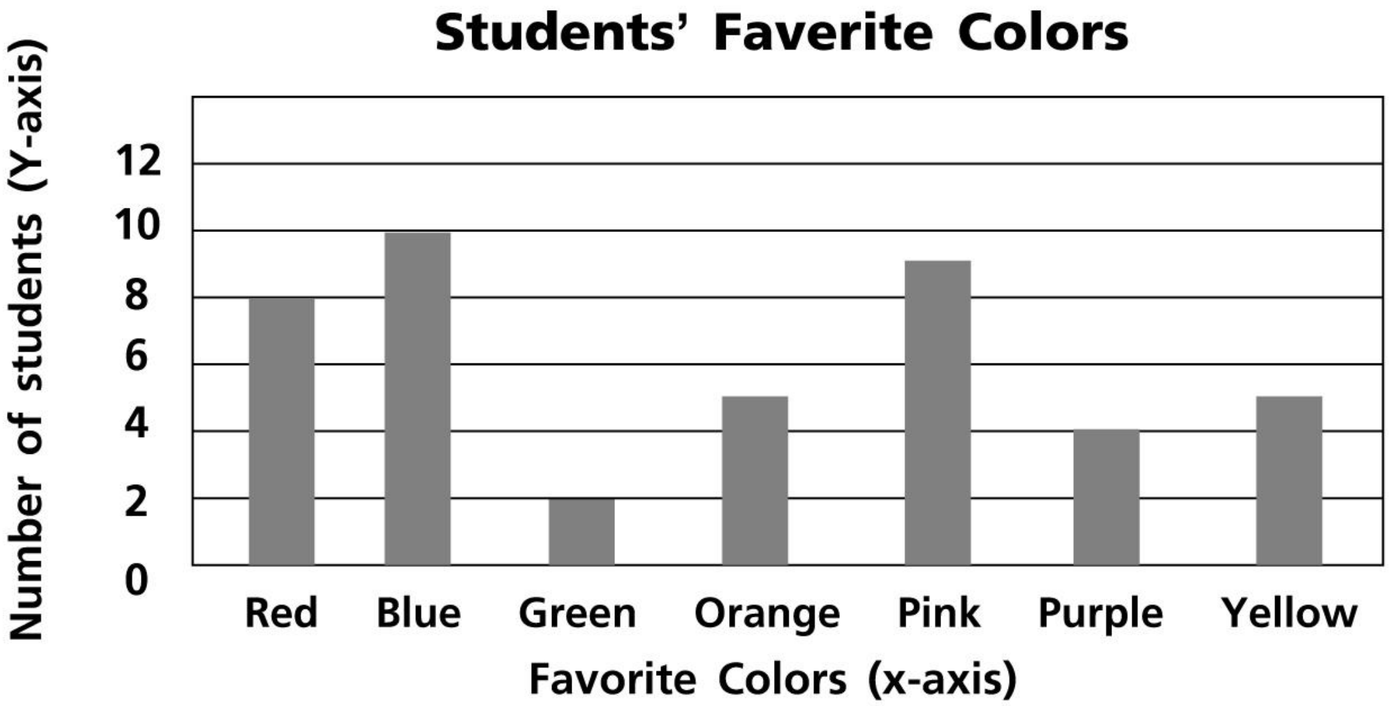

20. If three more students voted for purple, how many votes would purple have?

1. 10
2. 7
3. 4
4. 1

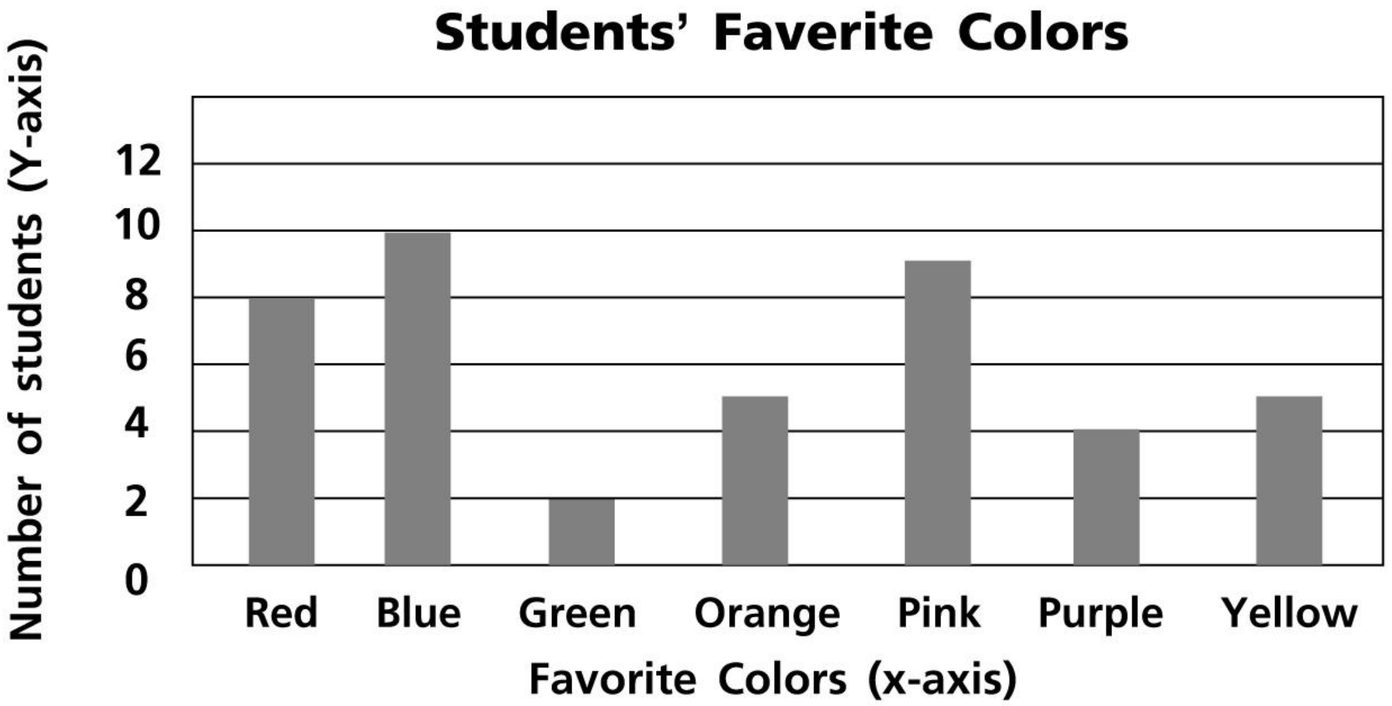

Questions 21 - 23

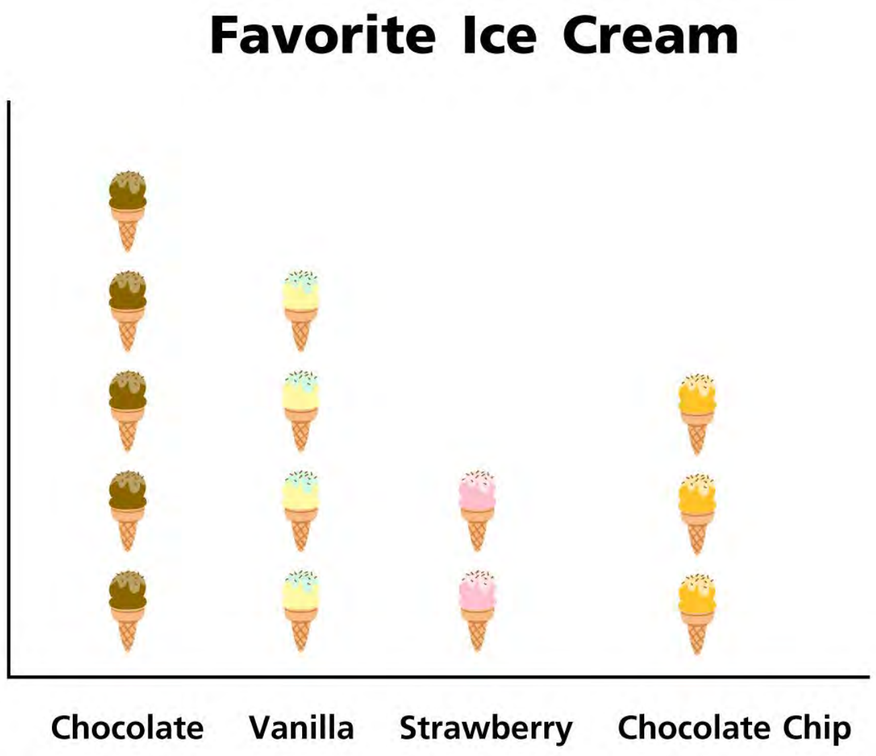

Read the picture graph to fine out how many people like different kinds of ice cream

21.

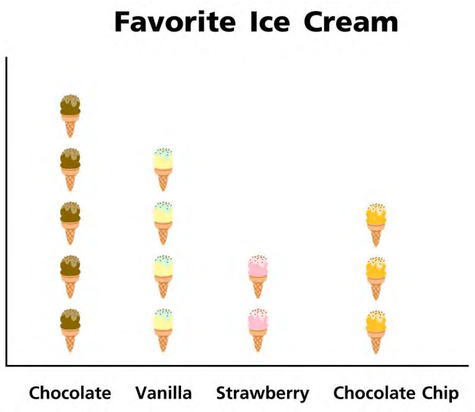

Which sentence is correct?

1. Chocolate chip ice cream is less popular than strawberry ice cream.
2. Vanilla and chocolate chip are equally popular.
3. Strawberry is the most popular ice cream flavor.
4. The number of people liking chocolate ice cream is smaller than the numbers of people liking vanilla ice cream and strawberry ice cream combined.

22.

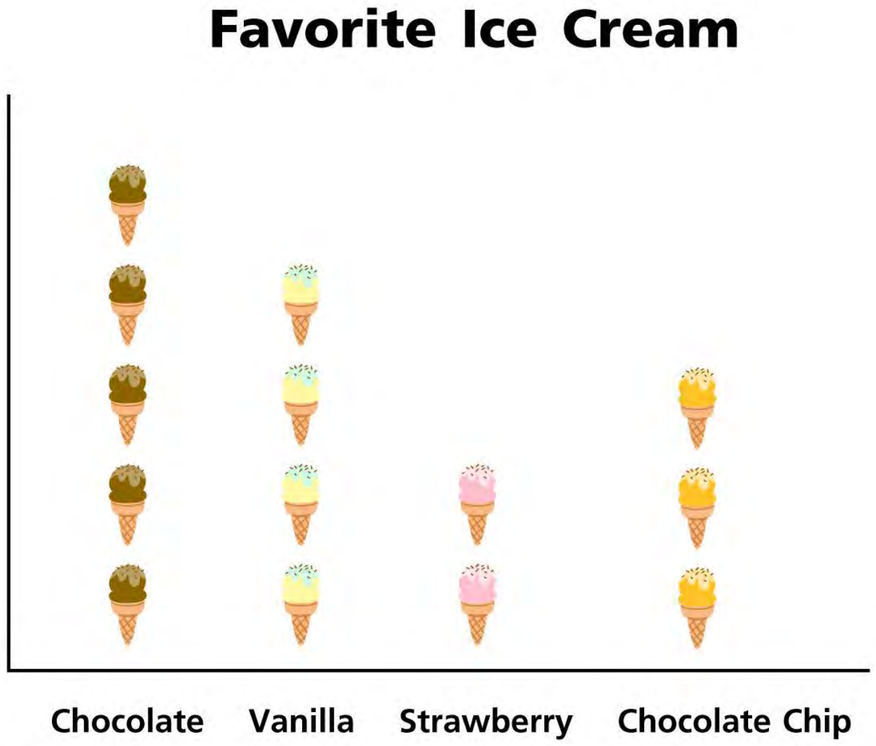

Which is the second most popular ice cream flavor?

1. Chocolate
2. Vanilla
3. Strawberry
4. Chocolate chip

22.

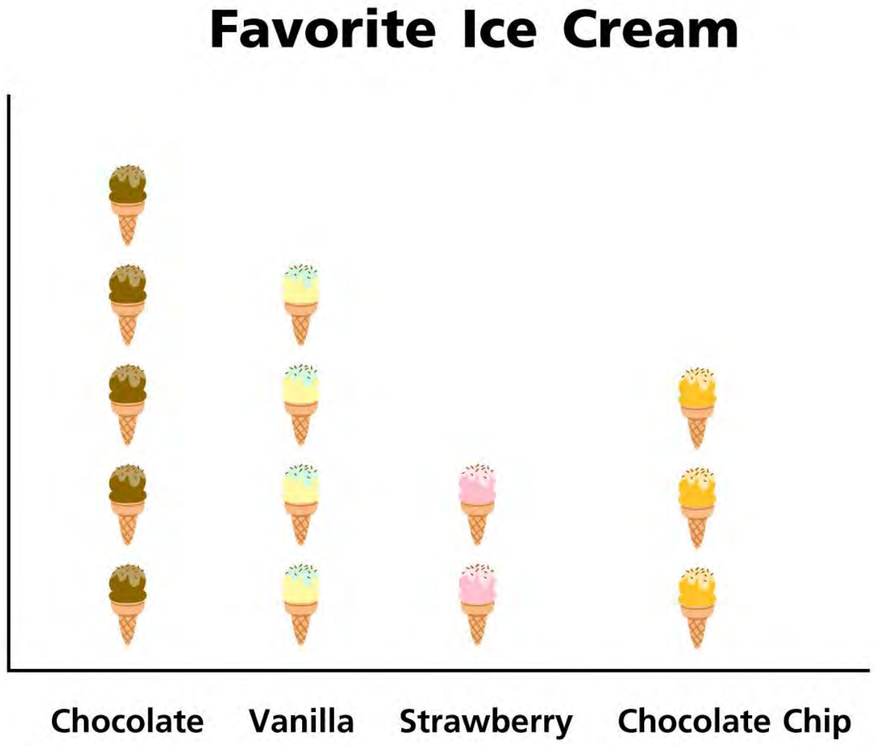

How many people were interviewed in total?

1. 5
2. 9
3. 11
4. 14

Reading

Graph